NOME _____ DATA: _____

PROFESSOR (A): _____ TURMA: _____

SUBTRAÇÃO EM ENIGMA

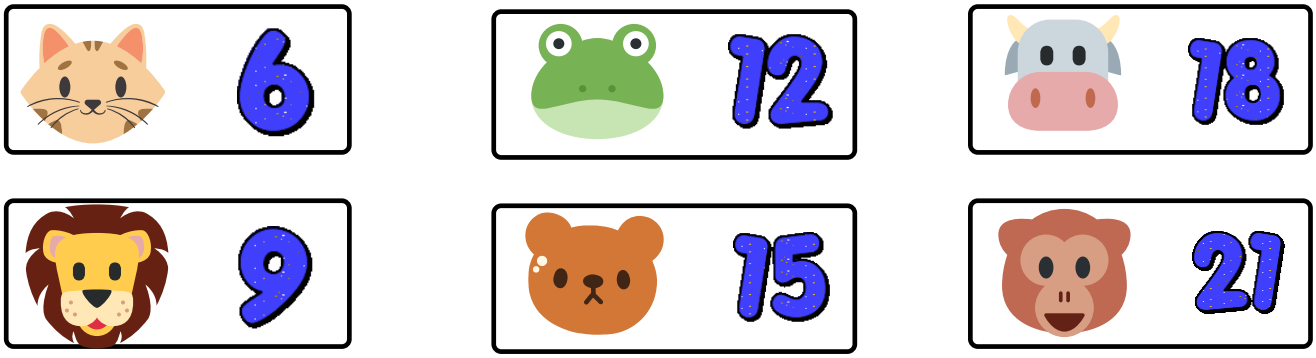

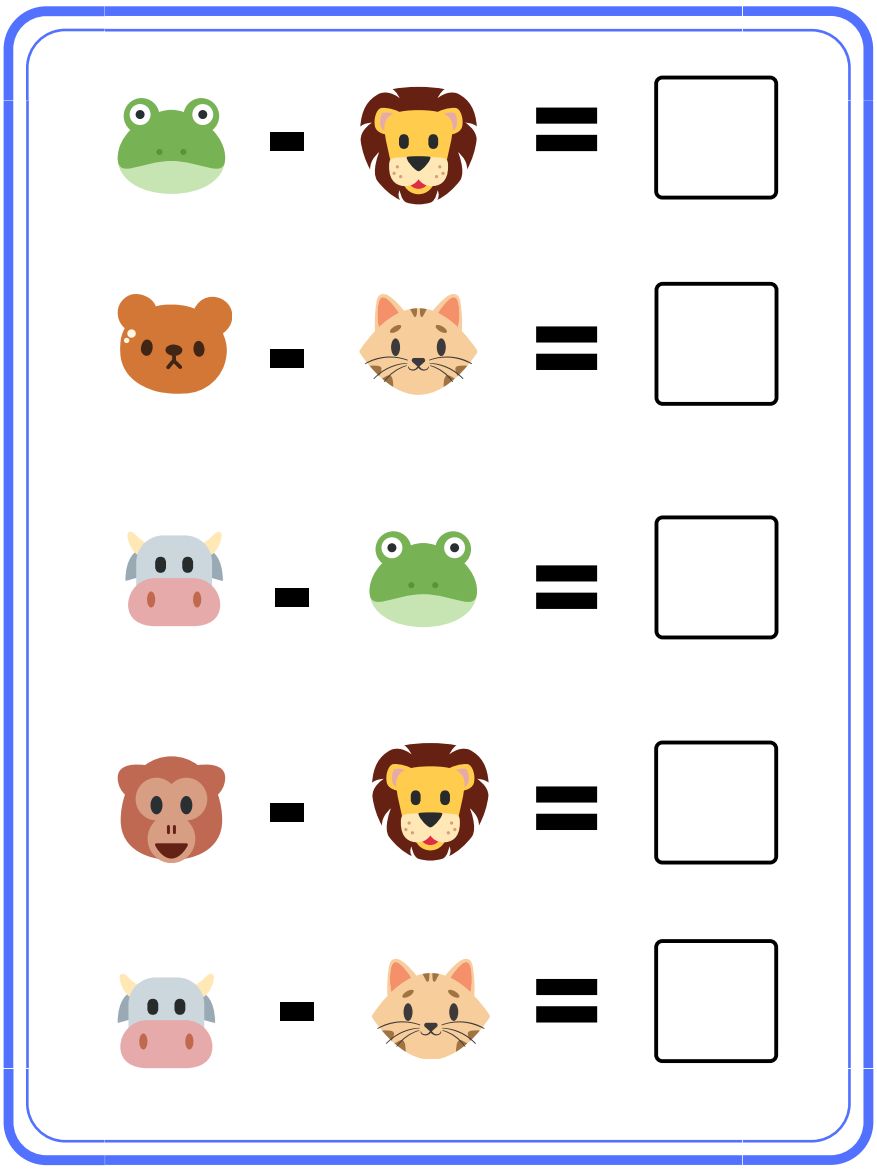

Realize as subtrações de acordo com o valor das figuras: