Nome: _____ Turma: _____

Professor (a): _____ Data: _____

# PEQUENO, MÉDIO E GRANDE

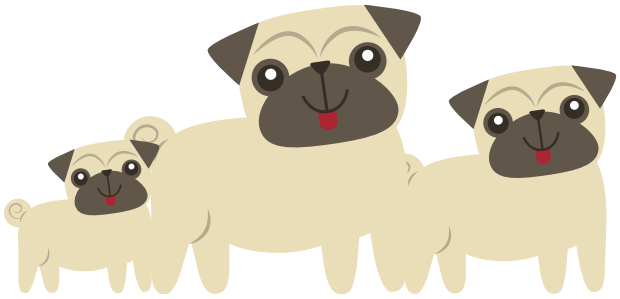

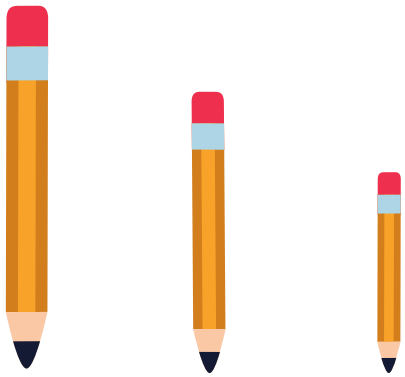

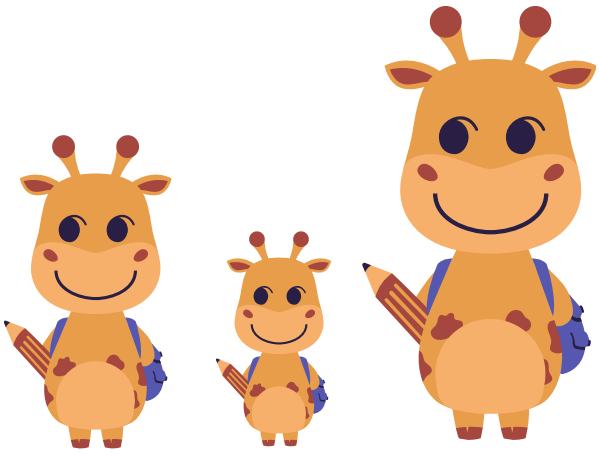

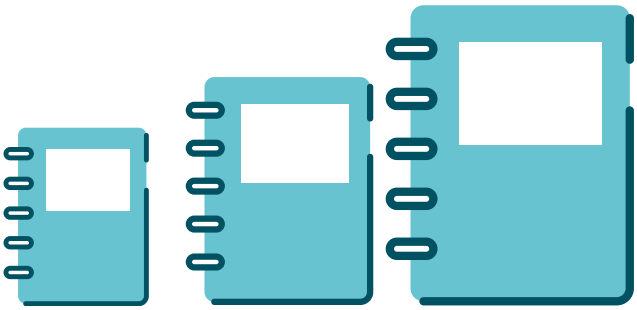

Enumere cada grupo para identificar os tamanhos de cada objeto:

Pequeno: 1 Médio: 2 Grande: 3